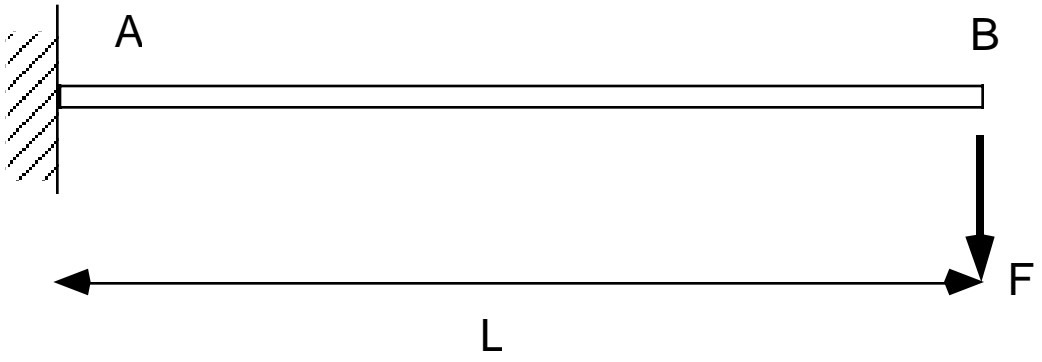

M4 Concept Question 1

For the idealization of a flag pole loaded at its tip, shown below, which is the most correct free body diagram?

1. 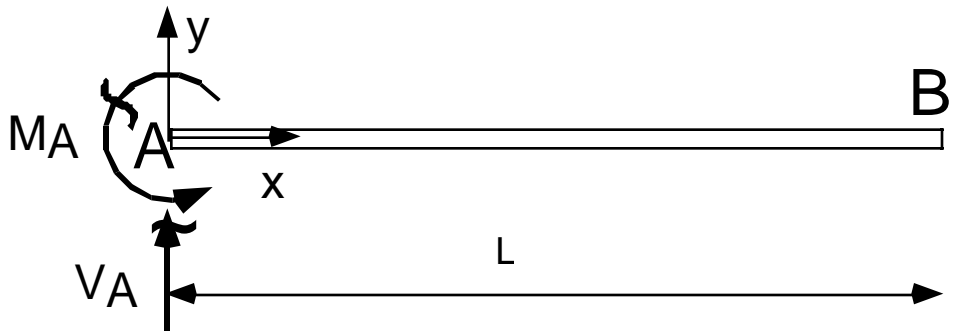

2. 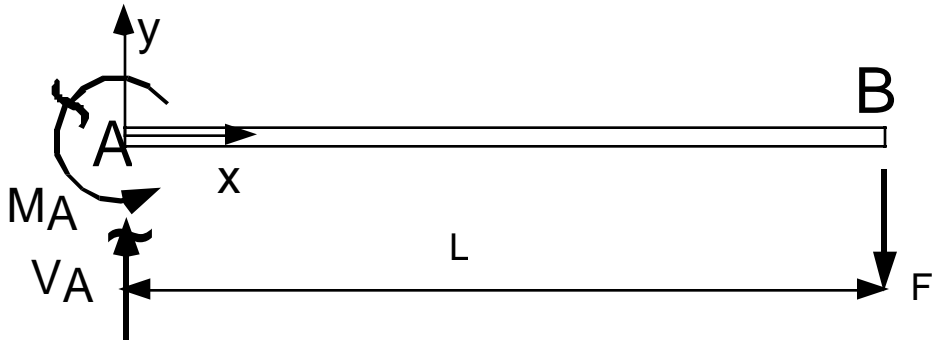

3. 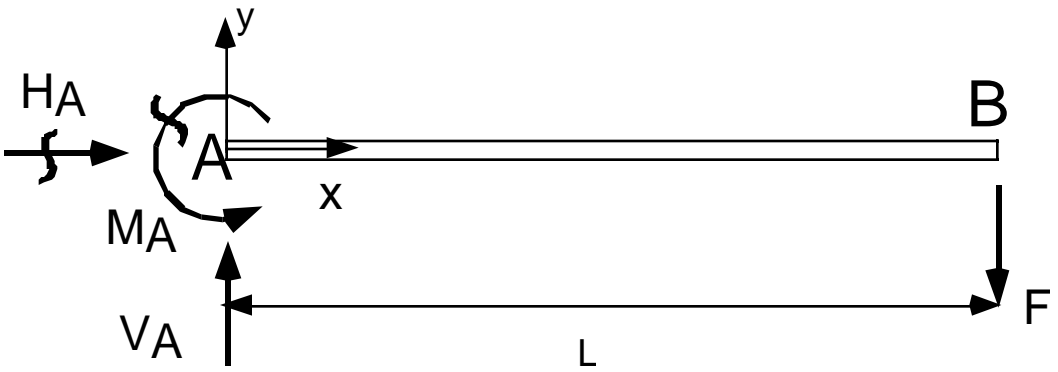

4. 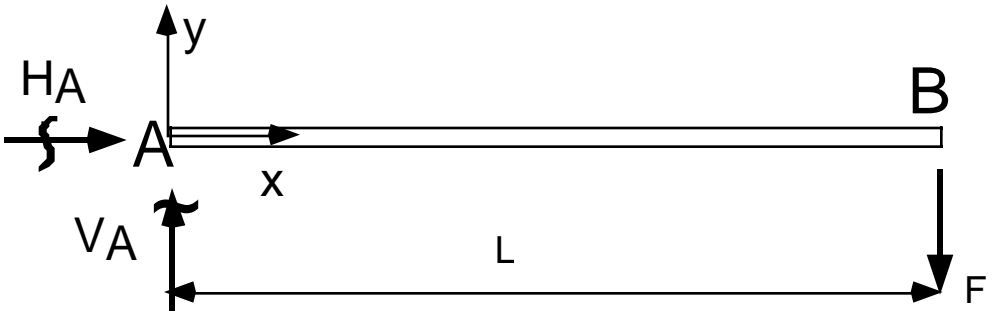

5. Some other answer. 6. Don't Know/ Understand

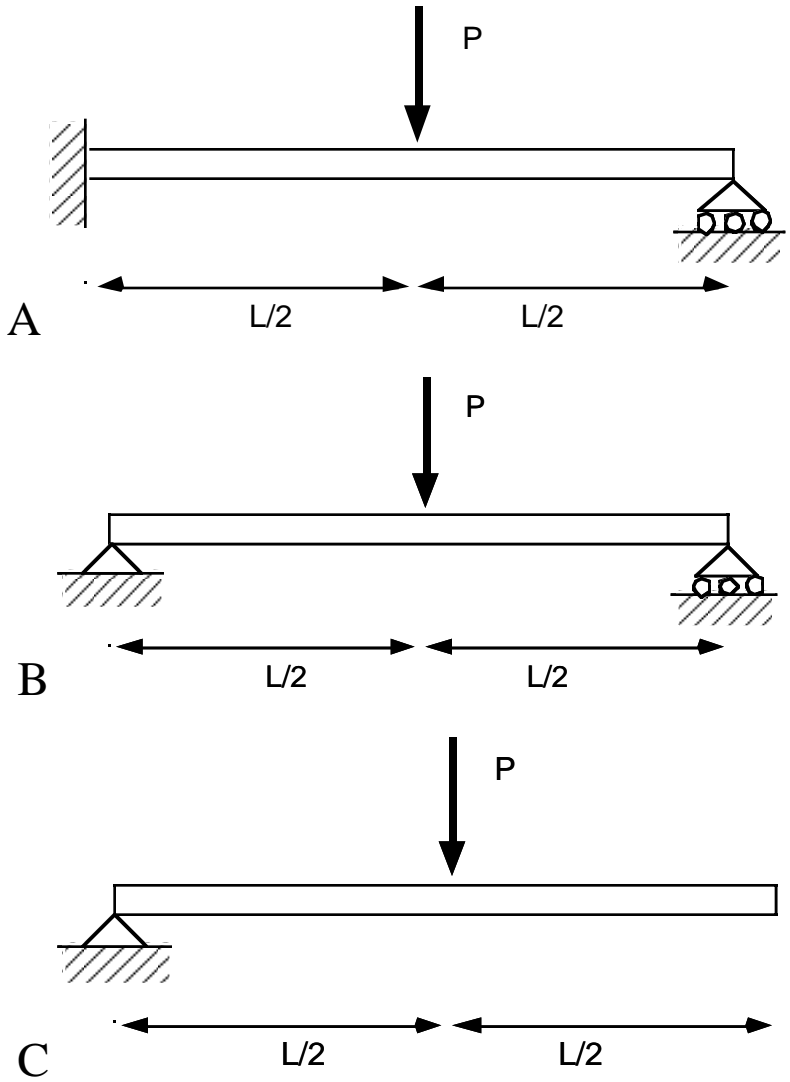

M4CQ2 For which of the beams shown below can one solve for the reaction forces with the information given?

An estimate for the magnitude of σ_{xx} in the beam would be:

1. A only
2. B only
3. C only
4. A and B only
5. B and C only
6. A and C only
7. A, B and C.
8. I don't know/don't understand.