Problem Wk.7.2: Nano Quiz

This problem is being submitted after the due date.

Due date: 3/17, 8:50am

Do all parts of this problem and then click Submit. There is only one Submit button, you should only do that when you are finished with all the parts of the problem.

Do not try to start another log in, you will lose what you typed.

There is a limited checking budget (10 checks) on this quiz.

You have 15 minutes. You must click submit before:

3/17, 8:50am

Part 1: Voltages

Find the indicated quantities in each of the following circuits.

1.

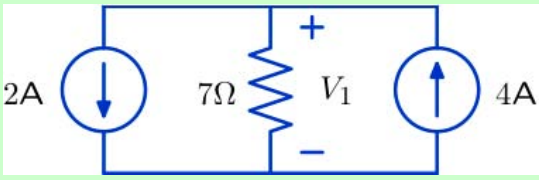

Give the voltage V_1 in this circuit

V_1 =
[Your response: is **incorrect.** A valid answer is: 14] Volts

2.

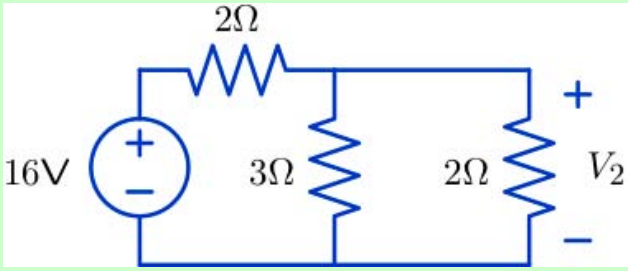

Give the voltage V_2 in this circuit

V_2 =
[Your response: is **incorrect.** A valid answer is: 6] Volts

3.

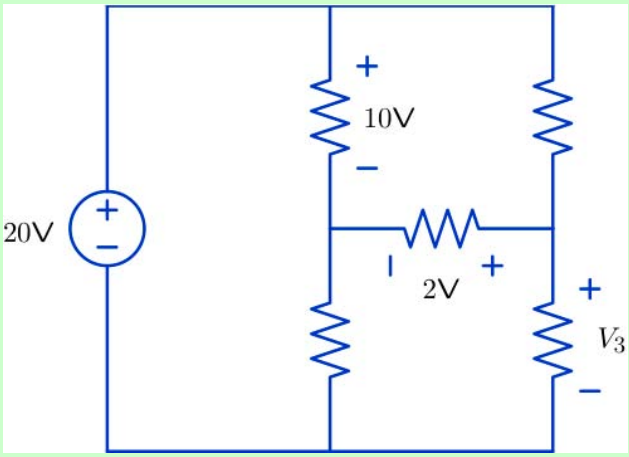

Give the voltage V_3 in this circuit

V_3 =
[Your response: is **incorrect.** A valid answer is: 12] Volts

10 checks left Check

Part 2: Enable Submit

Current time is: **4/11/2011, 12:21pm**

Click Submit before: **3/17, 8:50am**

Enter Done below

[ ]

and click Submit.

If this problem is submitted past the due time, this subproblem will be marked incorrect.

10 checks left Check

This is a multi-part problem, each part has its own Save and Check buttons but there is ONLY ONE Submit button for the WHOLE problem. Finish working on all the parts before you click on Submit.

Get Answers

Copyright © 2003 by Massachusetts Institute of Technology. All rights reserved. MIT
Send comments or questions to 6.01 On Line

MIT OpenCourseWare
http://ocw.mit.edu

6.01SC Introduction to Electrical Engineering and Computer Science

Spring 2011

For information about citing these materials or our Terms of Use, visit: http://ocw.mit.edu/terms.