6.302 Feedback Systems

Recitation 10: Nyquist Stability

Prof. Joel L. Dawson

Today's theme is going to be examples of using the Nyquist Stability Criterion. We're going to be counting encirclements of the "-1/k" point.

But first, we must be precise about how we count encirclements.

EXAMPLE 1:

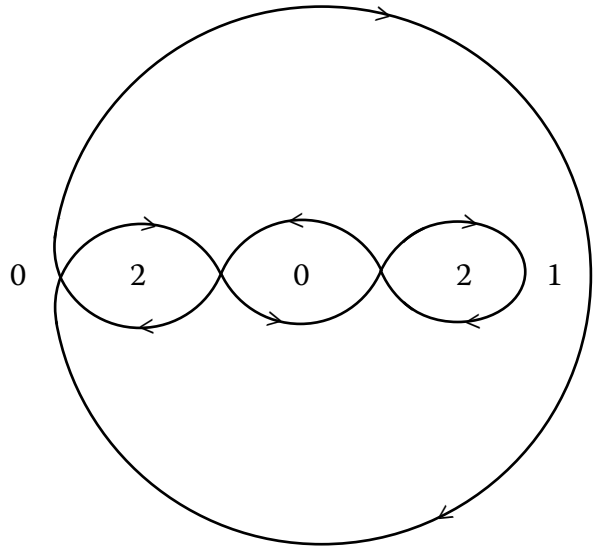

Problem: In each region, how many positive (clockwise) encirclements are there? The numbers in the regions are the answers. Notice that when counting encirclements, we are free to split the contour into any convenient number of continuous circles or loops.

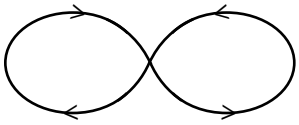

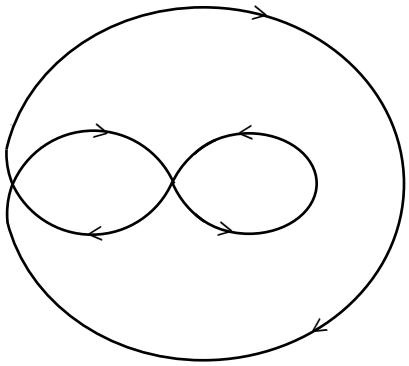

CLASS EXERCISE

Label the number of clockwise encirclements in the Nyquist plots below:

Cite as: Joel Dawson, course materials for 6.302 Feedback Systems, Spring 2007.
MIT OpenCourseWare (http://ocw.mit.edu/), Massachusetts Institute of Technology. Downloaded on [DD Month YYYY].

Now there is only one more difficulty to resolve: what to do with singularities on the jω axis?

$$\frac{L(s)}{k} = \frac{1}{s}$$

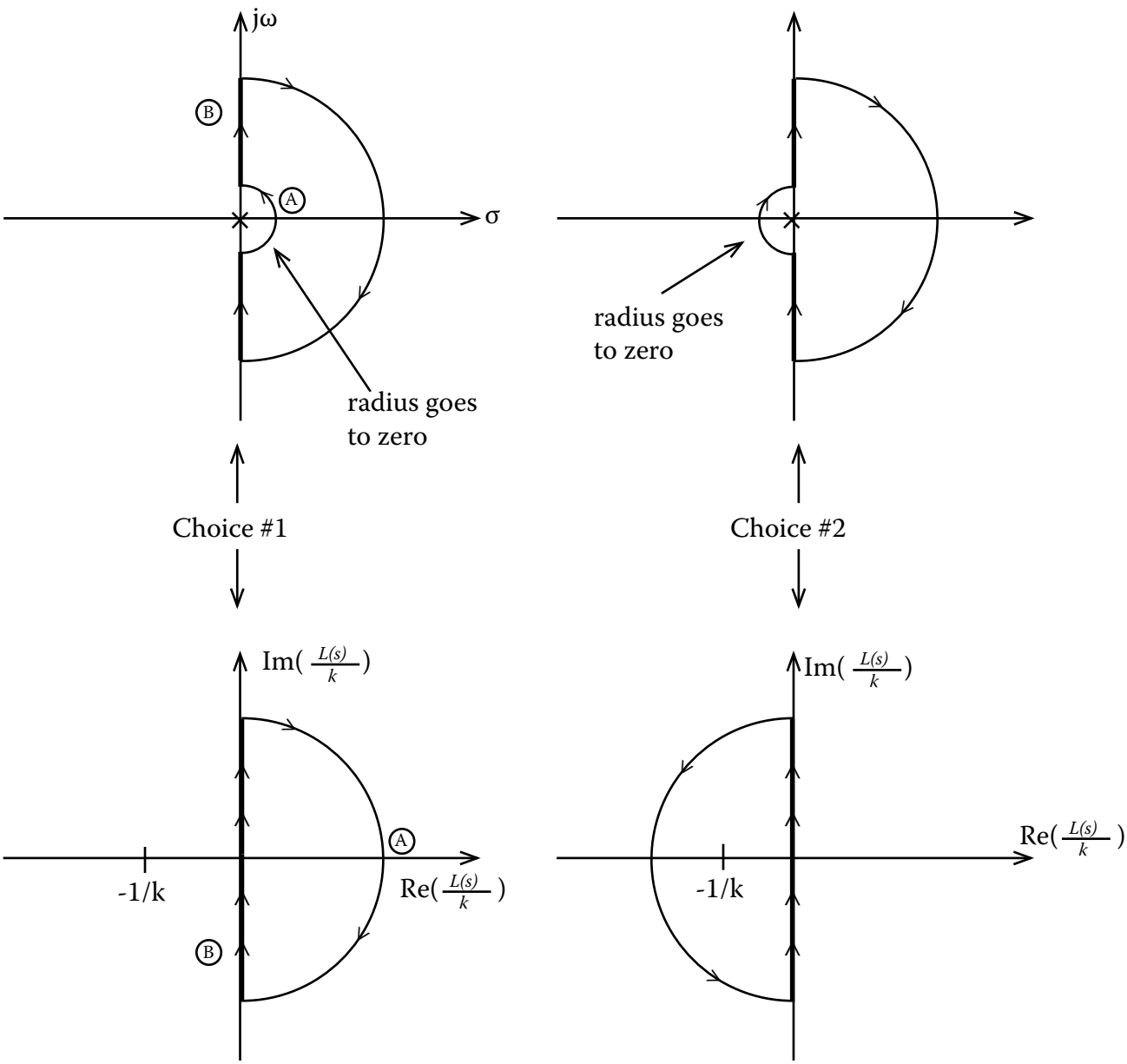

We actually have two choices:

Cite as: Joel Dawson, course materials for 6.302 Feedback Systems, Spring 2007.
MIT OpenCourseWare (http://ocw.mit.edu/), Massachusetts Institute of Technology. Downloaded on [DD Month YYYY].

Let's do the accounting for the two cases. Remember that we're calculating $Z = N + P$, and we want $Z = 0$ if the system is to be stable.

Choice #1

Range of k	P	N	Z	Stable?
$-\infty < k < 0$	0	1	1	NO
$0 < k < \infty$	0	0	0	YES

Choice #2

$-\infty < k < 0$	1	0	1	NO
$0 < k < \infty$	1	-1	0	YES

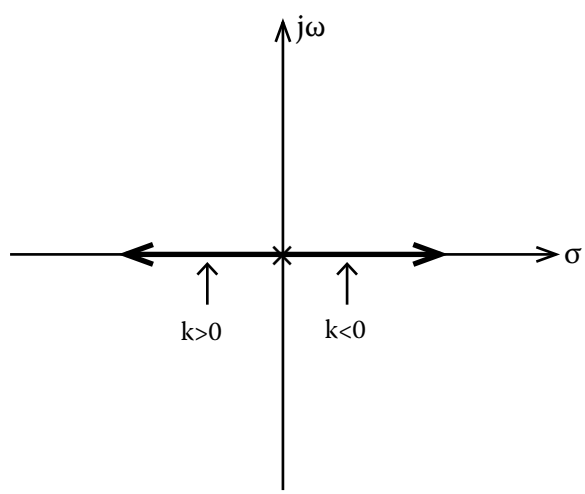

Either choice gives you the right answer! And both choices give agreement with root locus:

We have all of the basic tools now...we can proceed now to even more complex examples. There's one more trick that can help you, which is that bode plots can be a tremendous help in drawing complicated Nyquist contours.

EXAMPLE: $$\frac{L(s)}{k} = \frac{1}{(s+1)(10^{-2}s+1)}$$

Cite as: Joel Dawson, course materials for 6.302 Feedback Systems, Spring 2007.
MIT OpenCourseWare (http://ocw.mit.edu/), Massachusetts Institute of Technology. Downloaded on [DD Month YYYY].

6.302 Feedback Systems

Recitation 10: Nyquist Stability

Prof. Joel L. Dawson

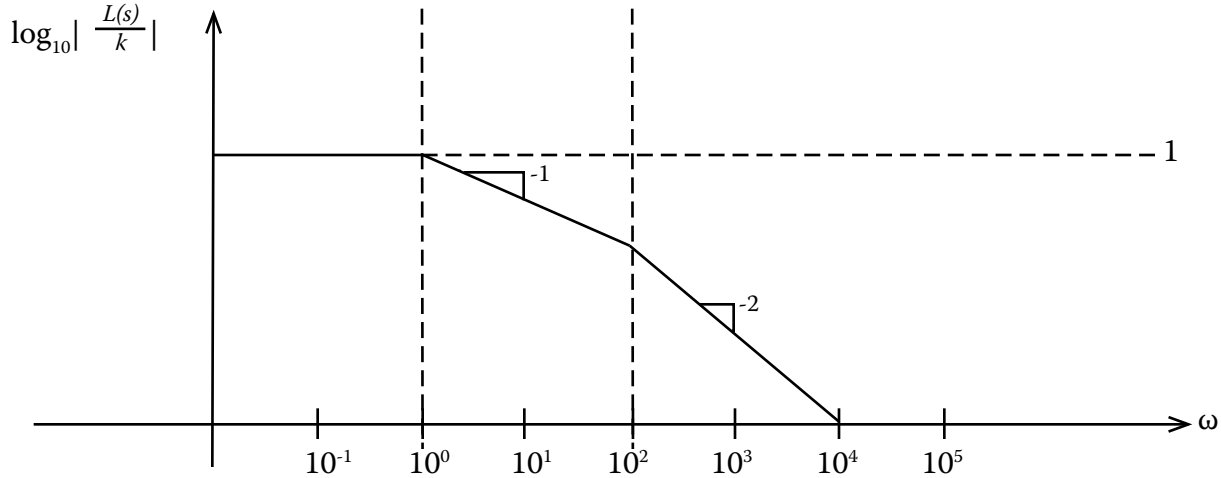

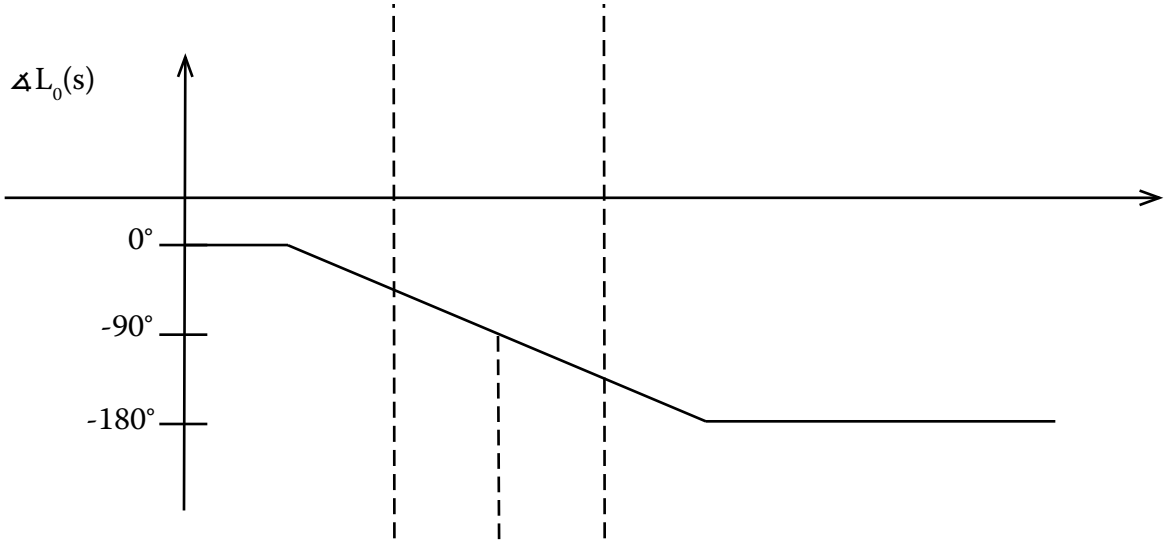

Consider the Bode Plot: $\dfrac{1}{(s+1)(10^{-2}s+1)}$

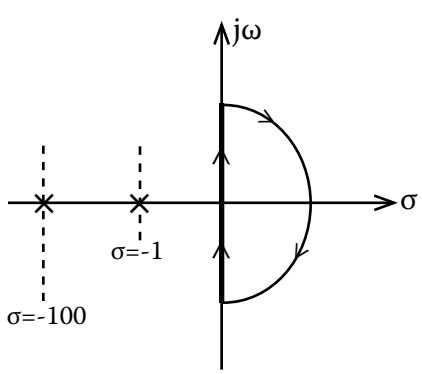

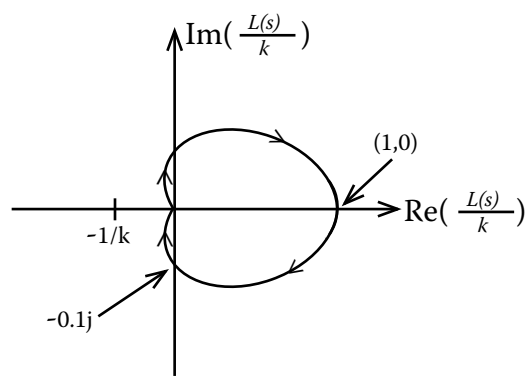

Hits 90° @ $\omega = 10 \Rightarrow \left|\frac{L(s)}{k}\right| = \left|\frac{1}{(10j+1)(0.1j+1)}\right|$

≈ 0.1

Cite as: Joel Dawson, course materials for 6.302 Feedback Systems, Spring 2007.
MIT OpenCourseWare (http://ocw.mit.edu/), Massachusetts Institute of Technology. Downloaded on [DD Month YYYY].

We can now do the normal accounting:

Range of k	P	N	Z	Stable?
$-\infty < k < -1$	0	1	1	NO
$-1 < k < 0$	0	0	0	YES
$0 < k < \infty$	0	0	0	YES

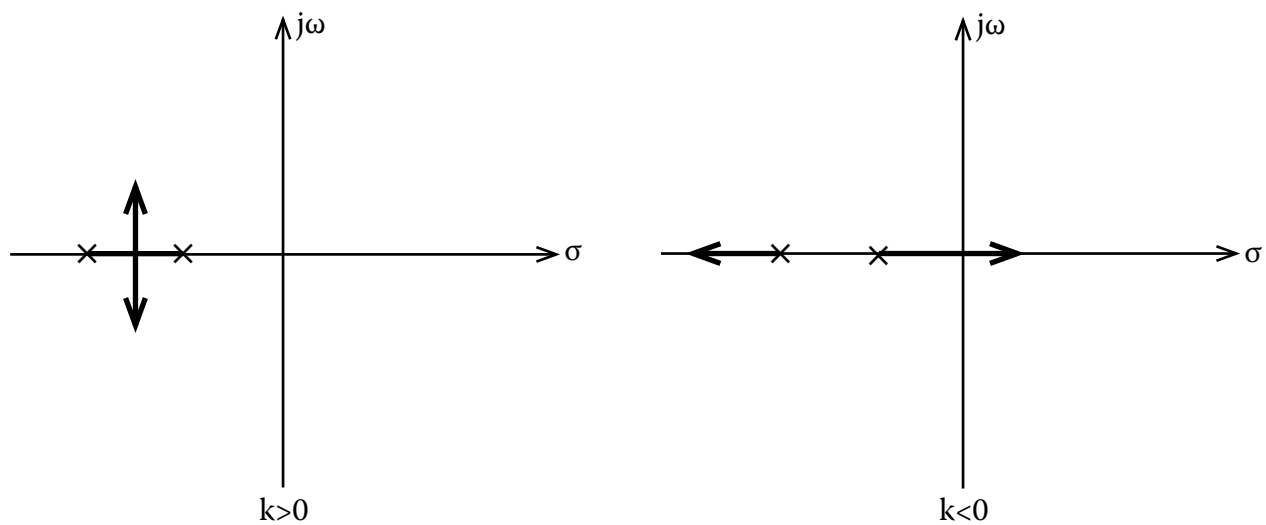

And check our results with root locus:

And now an impressive example, just in case you thought EXAMPLE 1 was some kind of joke...!

$$\frac{L(s)}{k} = \frac{(10^{-2}s + 1)^2}{(s+1)^3(10^{-3}s + 1)^2}$$

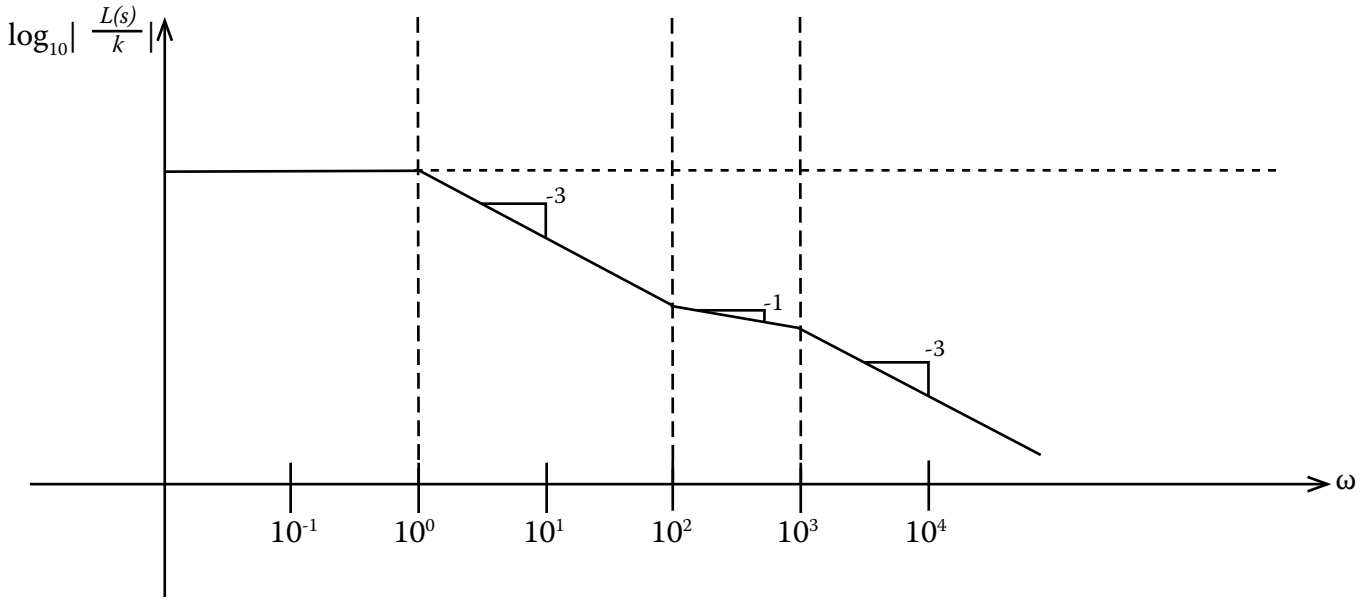

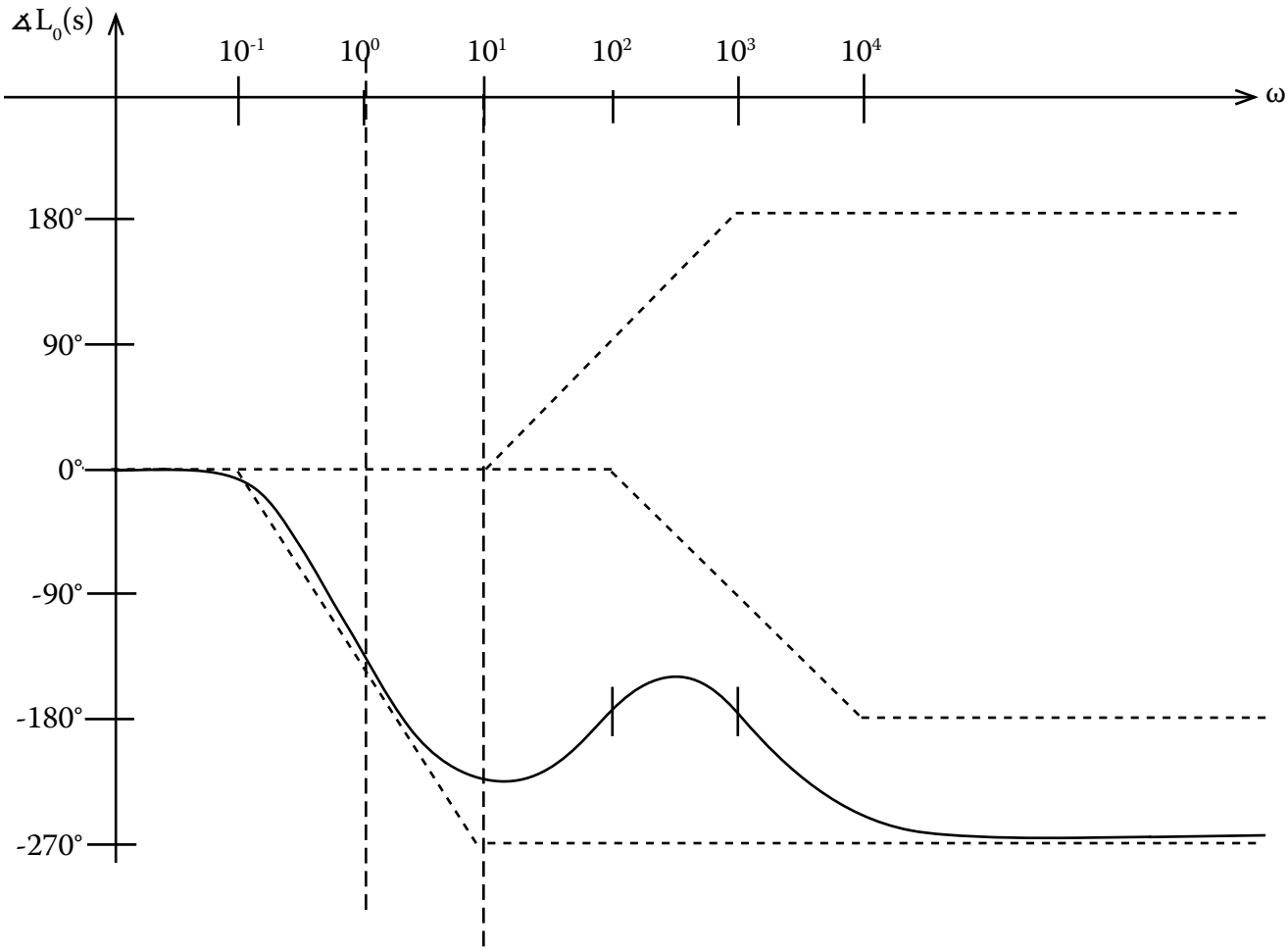

Begin by doing a Bode Plot ⇒

Cite as: Joel Dawson, course materials for 6.302 Feedback Systems, Spring 2007.
MIT OpenCourseWare (http://ocw.mit.edu/), Massachusetts Institute of Technology. Downloaded on [DD Month YYYY].

Cite as: Joel Dawson, course materials for 6.302 Feedback Systems, Spring 2007.
MIT OpenCourseWare (http://ocw.mit.edu/), Massachusetts Institute of Technology. Downloaded on [DD Month YYYY].

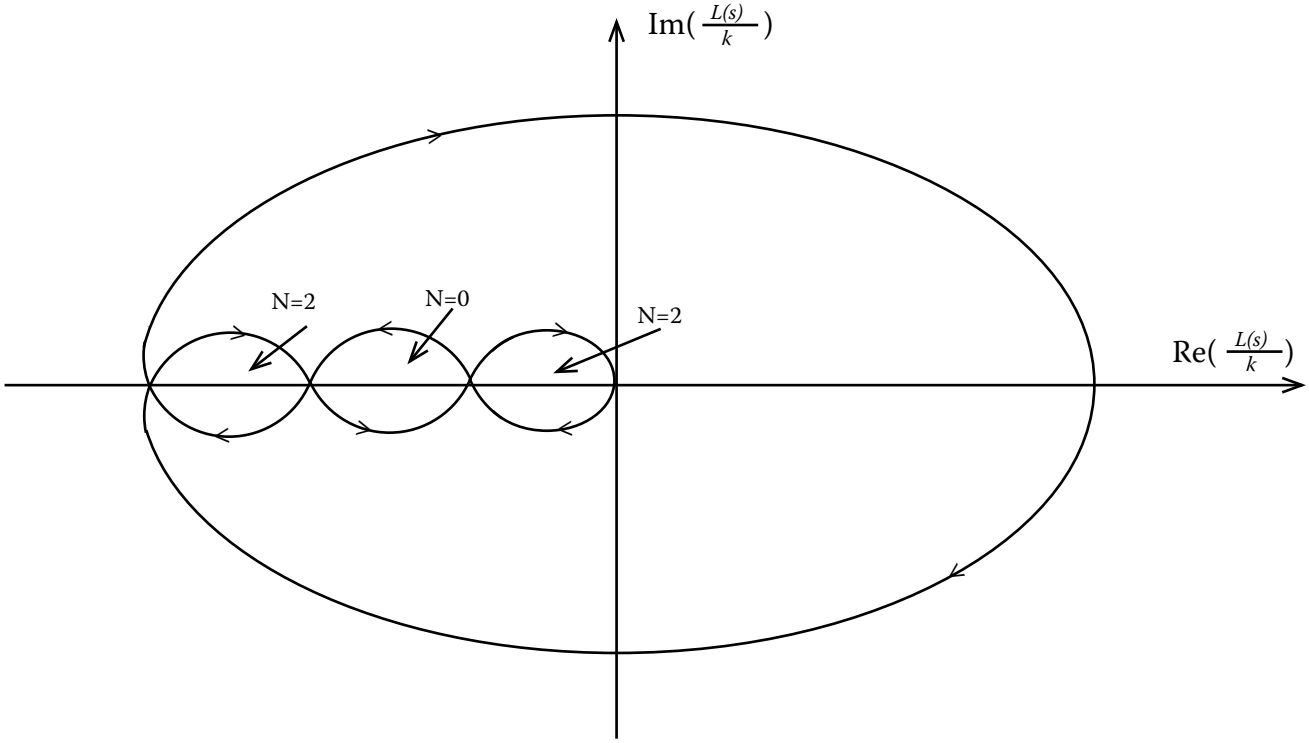

Root Locus

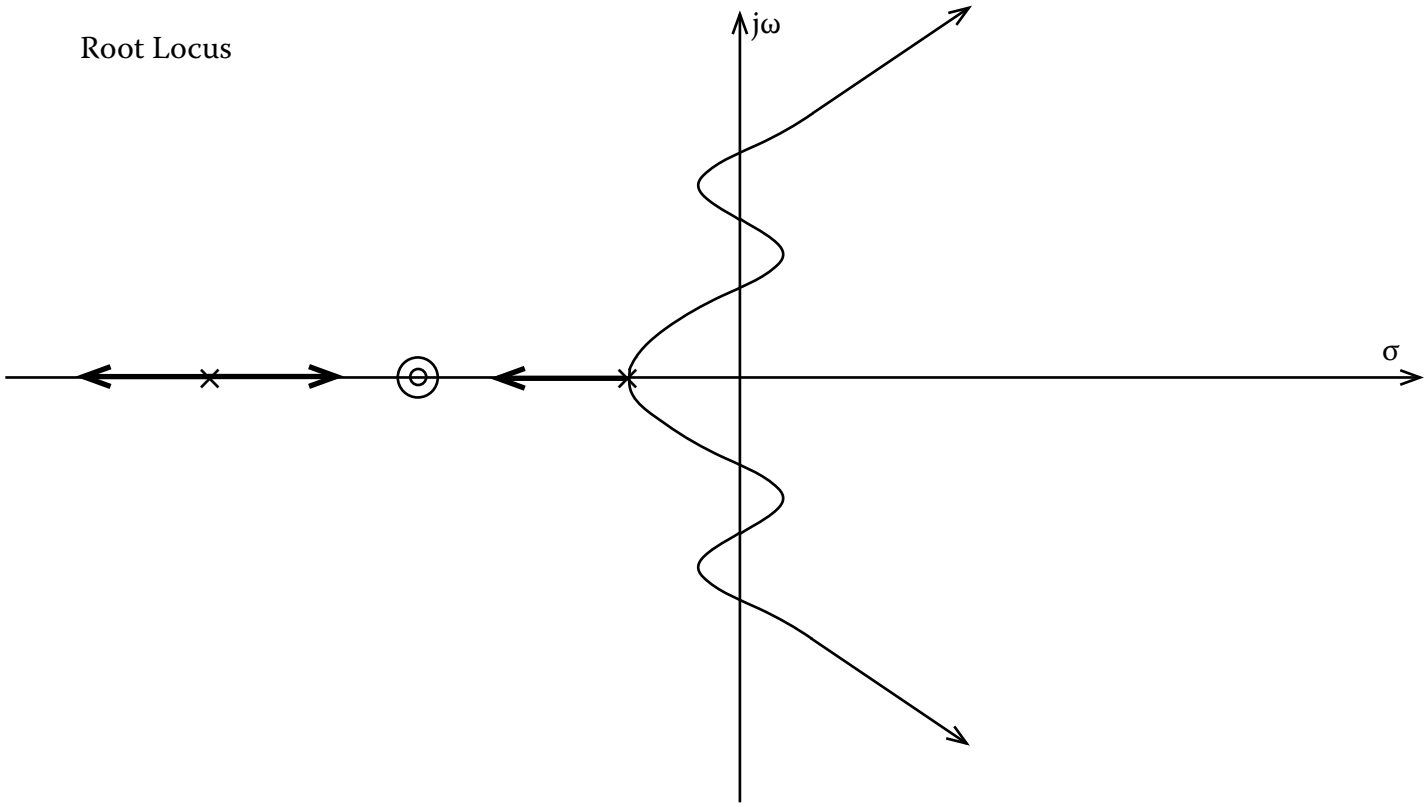

Cite as: Joel Dawson, course materials for 6.302 Feedback Systems, Spring 2007.
MIT OpenCourseWare (http://ocw.mit.edu/), Massachusetts Institute of Technology. Downloaded on [DD Month YYYY].

This is a PRIME EXAMPLE of a conditionally stable system.

Now look back at the Bode Plot, and observe where the phase crossings of 180˚ are taking place. The "bubble" on the Nyquist plot where N = 0 is located at around $1/k = 10^{-6.5}$.

Let $k=10^{6.5}$then, and return to the Bode Plot. You'll discover that the first time the phase hits 180˚, the magnitude of the loop transmission is greater than unity!! But for this value of k, the Nyquist Criterion says the system is stable.

Nyquist is right...we can't trust our intuition in this case.

Cite as: Joel Dawson, course materials for 6.302 Feedback Systems, Spring 2007.
MIT OpenCourseWare (http://ocw.mit.edu/), Massachusetts Institute of Technology. Downloaded on [DD Month YYYY].